Counting

Skills of learning

Q: Count the shapes and Circle the correct answer ?

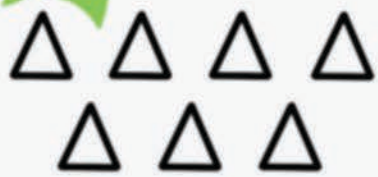 5 7	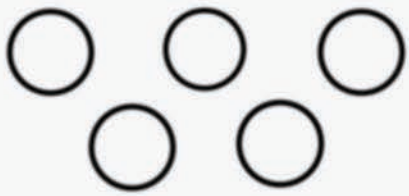 3 5
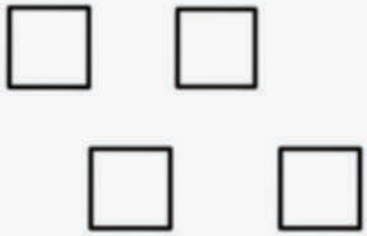 4 6	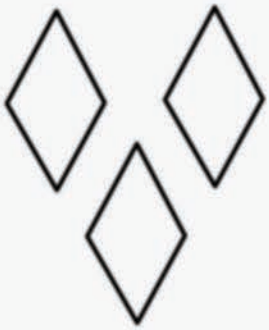 3 5
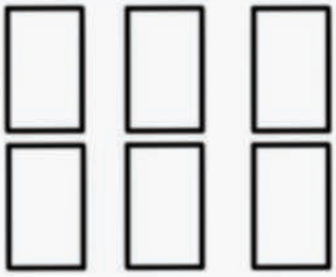 3 6	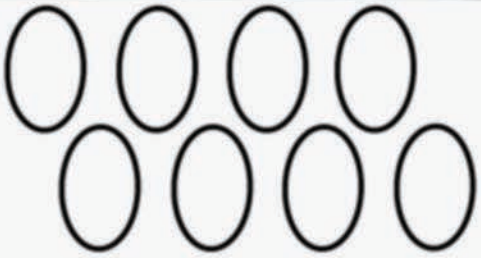 8 9

forkids.education © All rights reserved